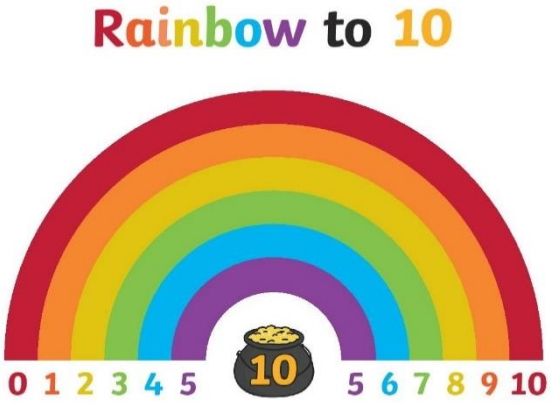

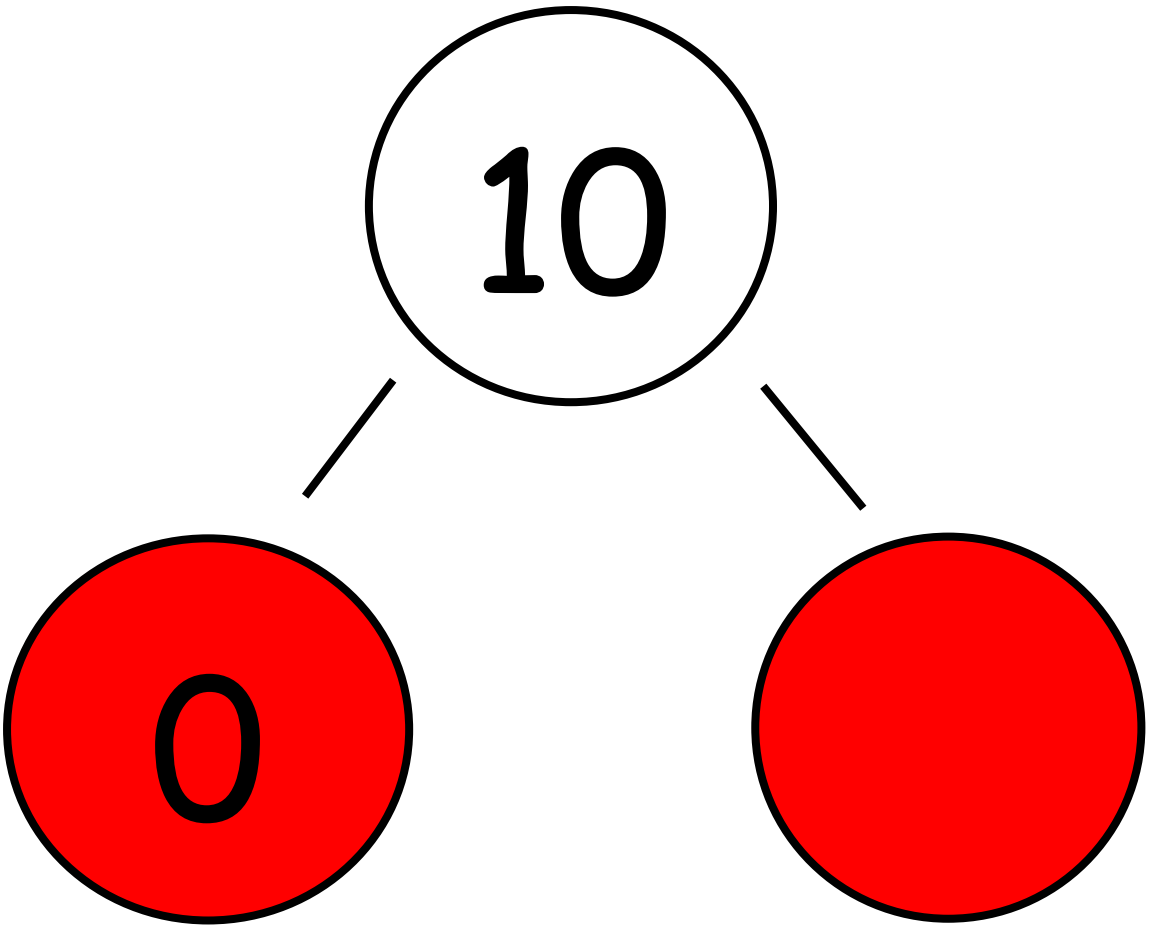

Fill in the missing number to make 10 and write a number sentence.

____ + ____ = ____

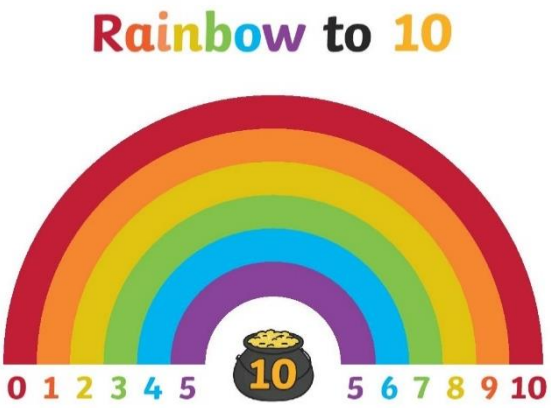

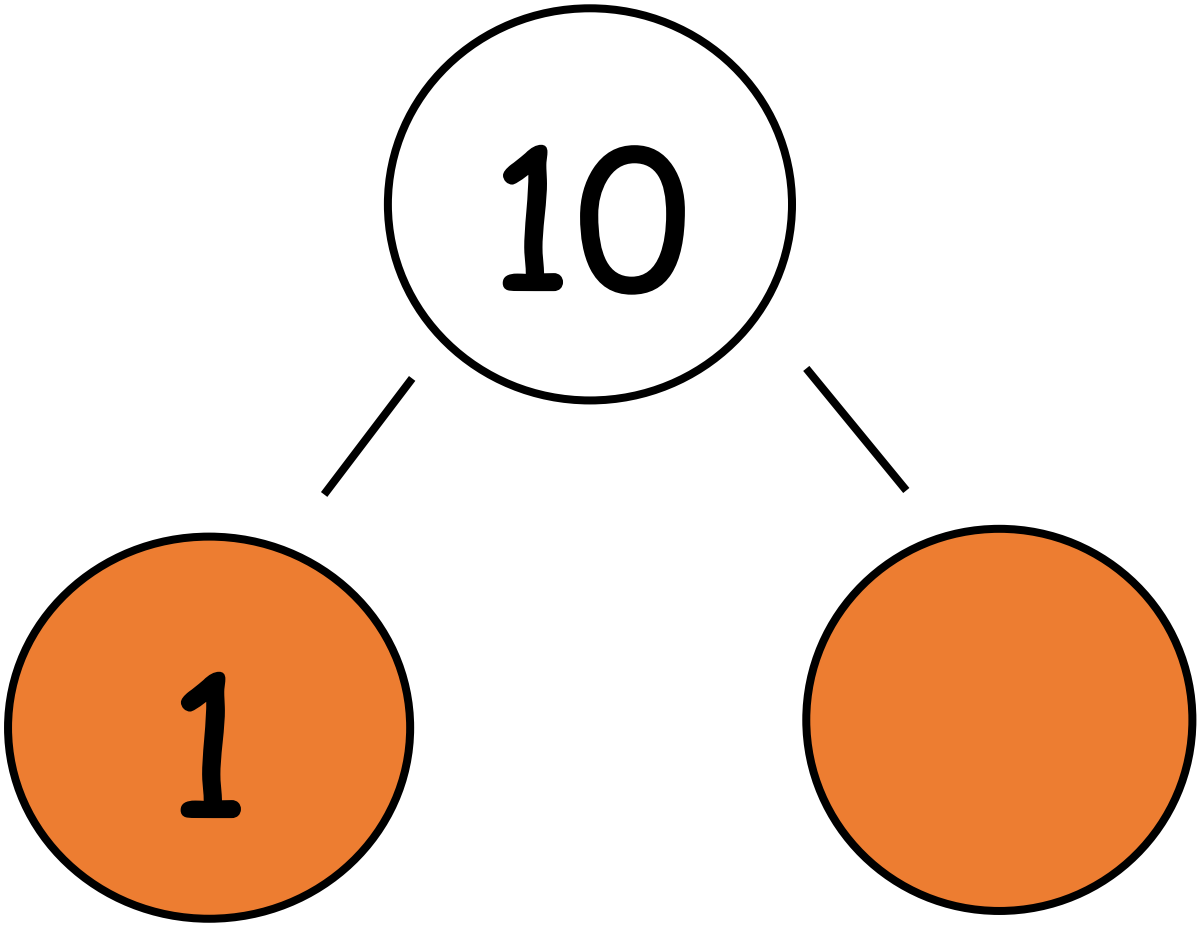

Fill in the missing number to make 10 and write a number sentence.

____ + ____ = ____

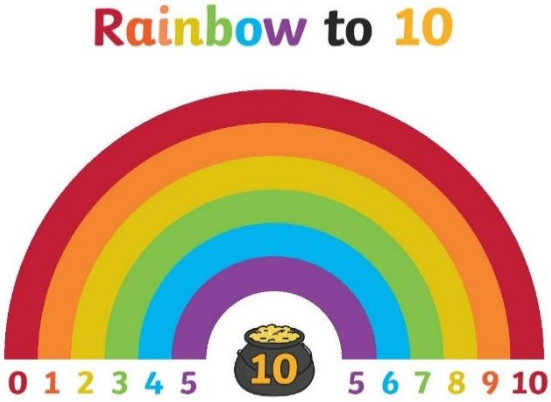

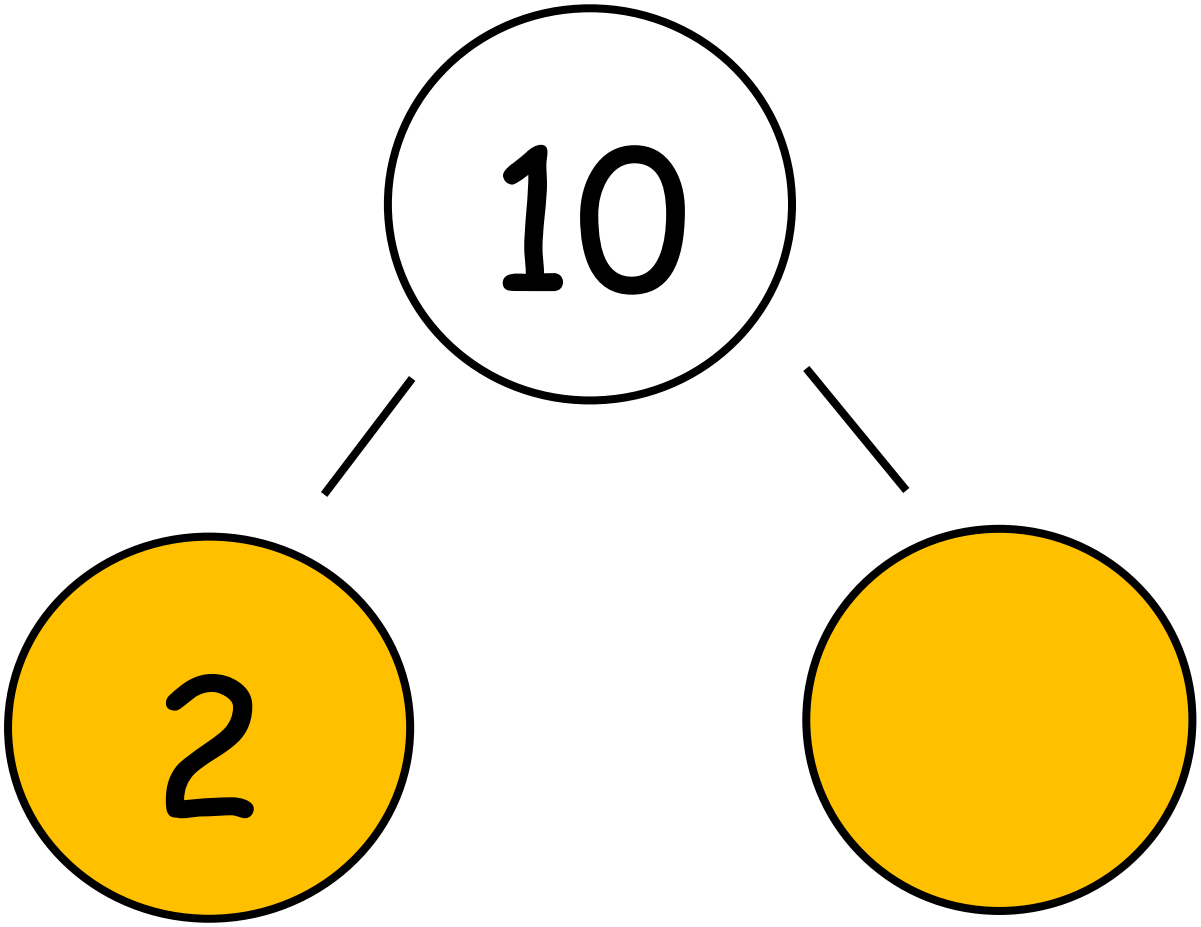

Fill in the missing number to make 10 and write a number sentence.

____ + ____ = ____

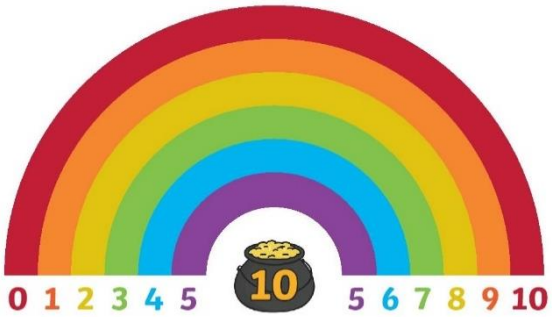

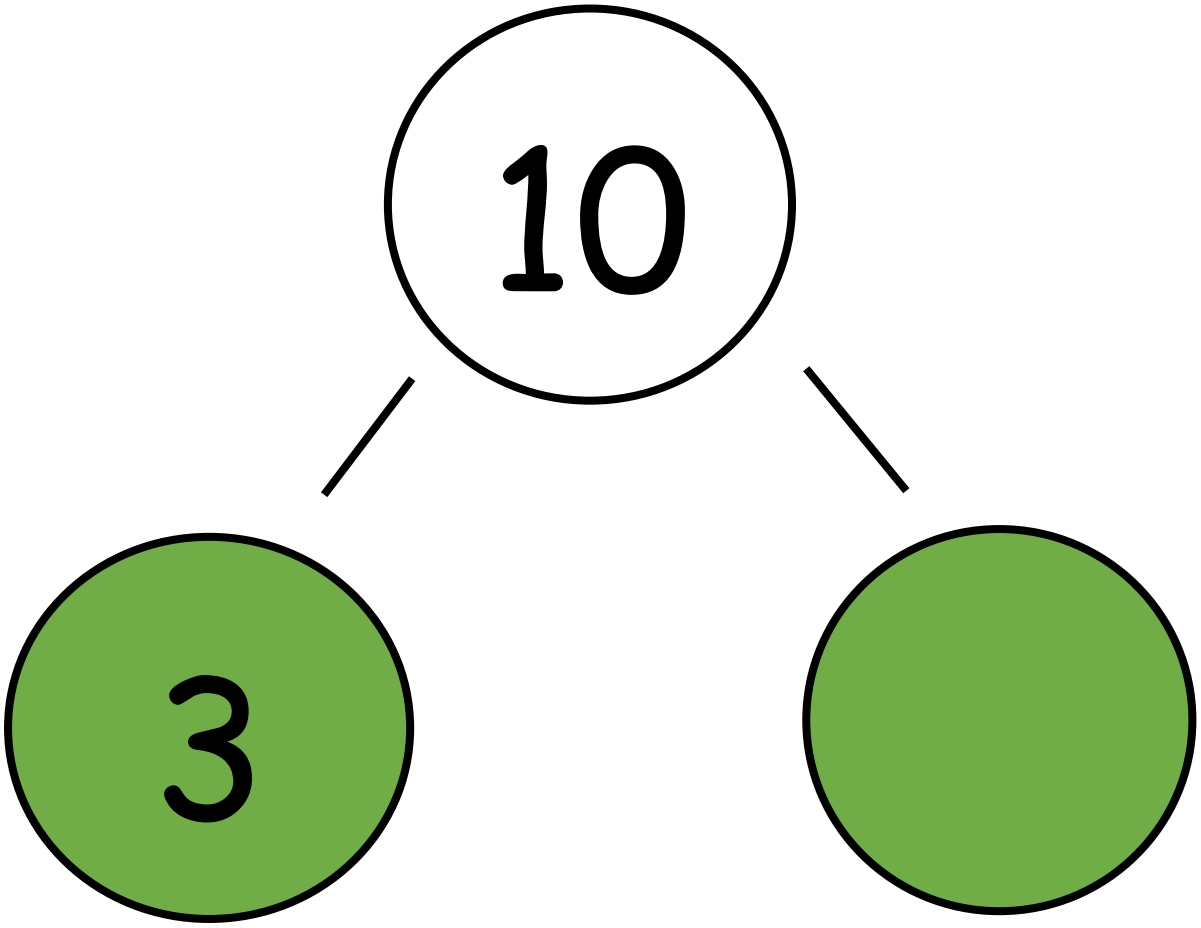

Fill in the missing number to make 10 and write a number sentence.

Rainbow to 10

____ + ____ = ____

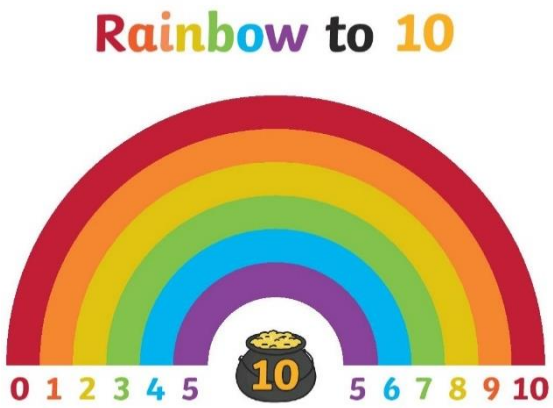

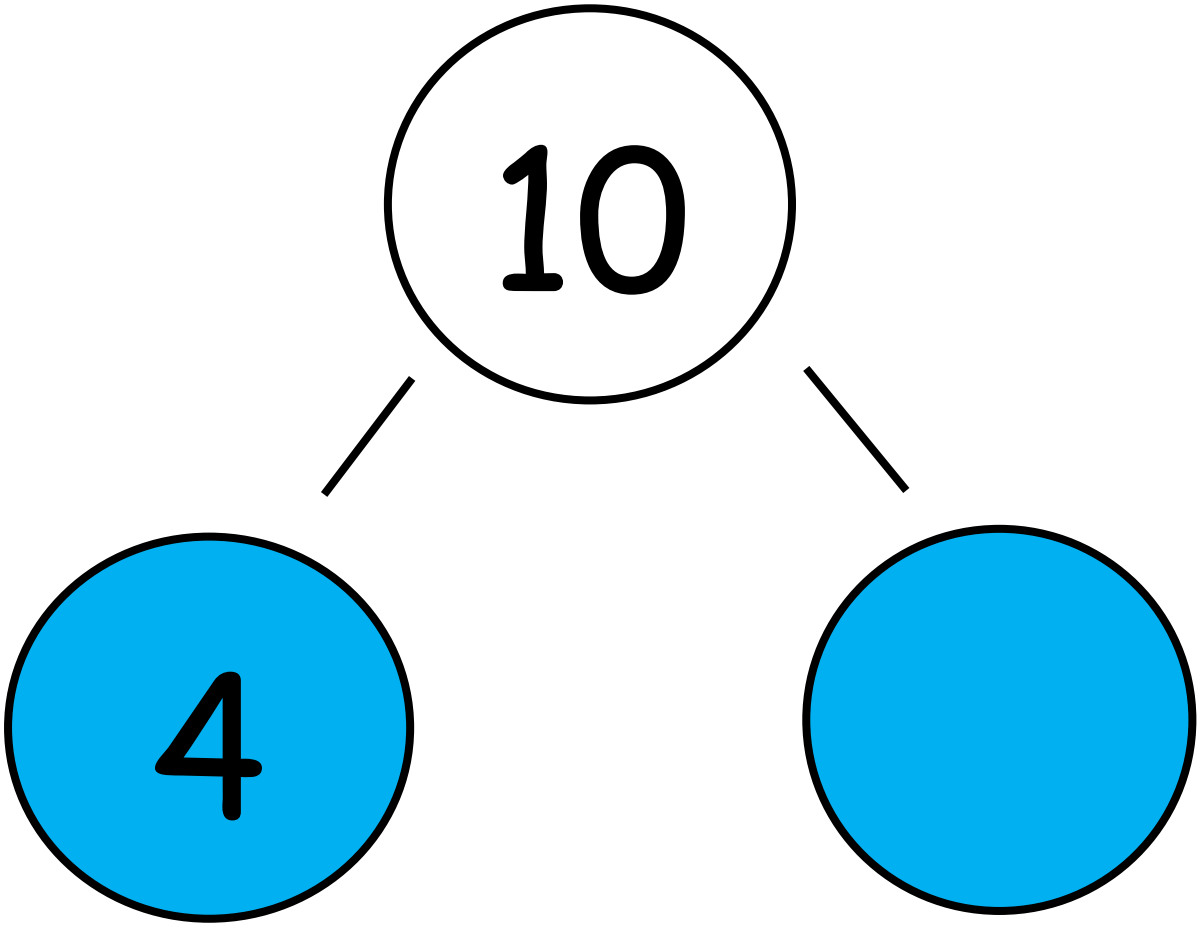

Fill in the missing number to make 10 and write a number sentence.

____ + ____ = ____

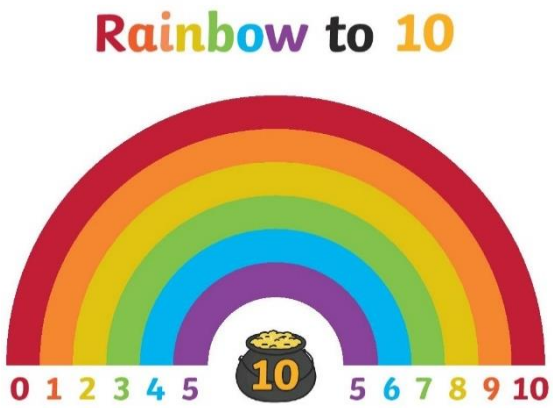

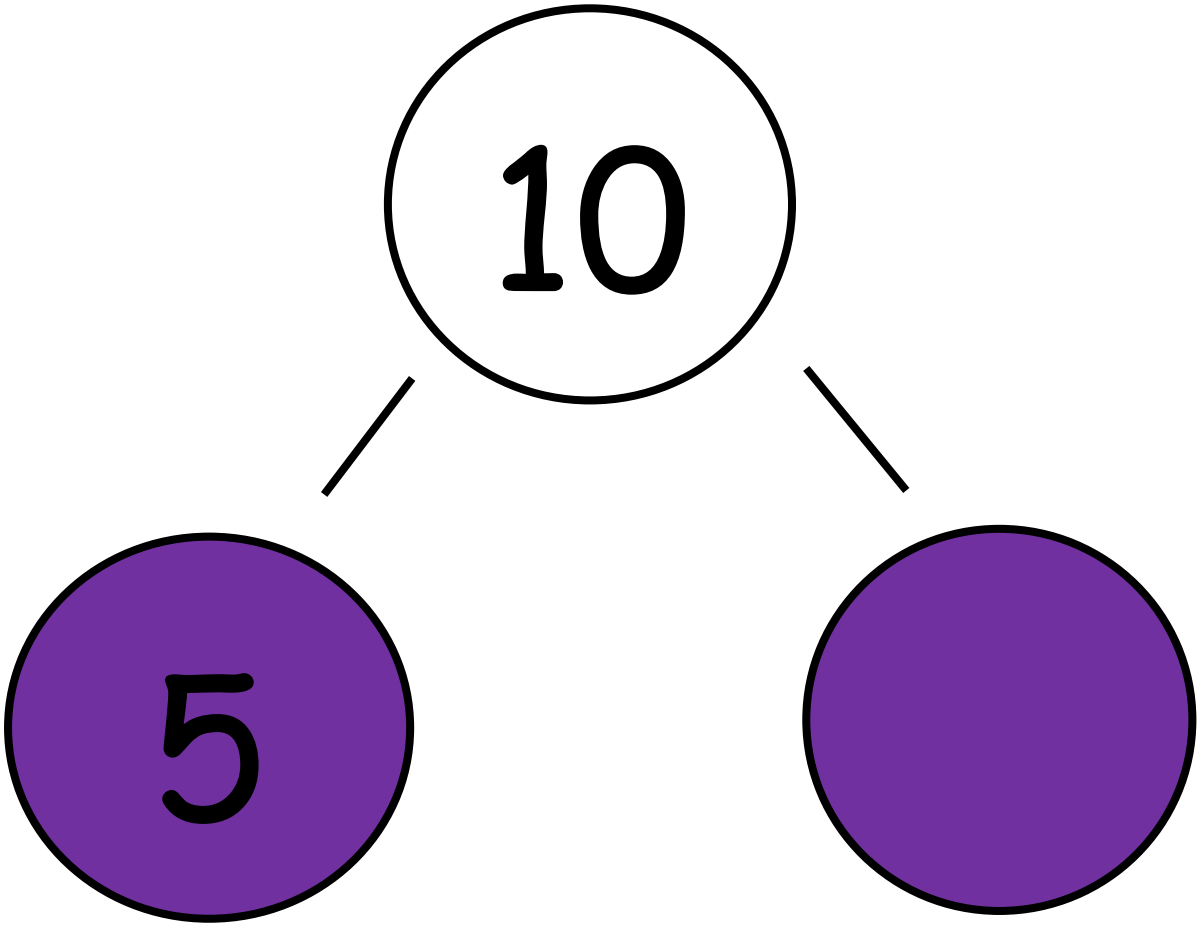

Fill in the missing number to make 10 and write a number sentence.

____ + ____ = ____